ESCOLA: _____

NOME: _____

PROFESSOR: _____ DATA: ___/___ /_____

SUBTRAÇÃO

1 -

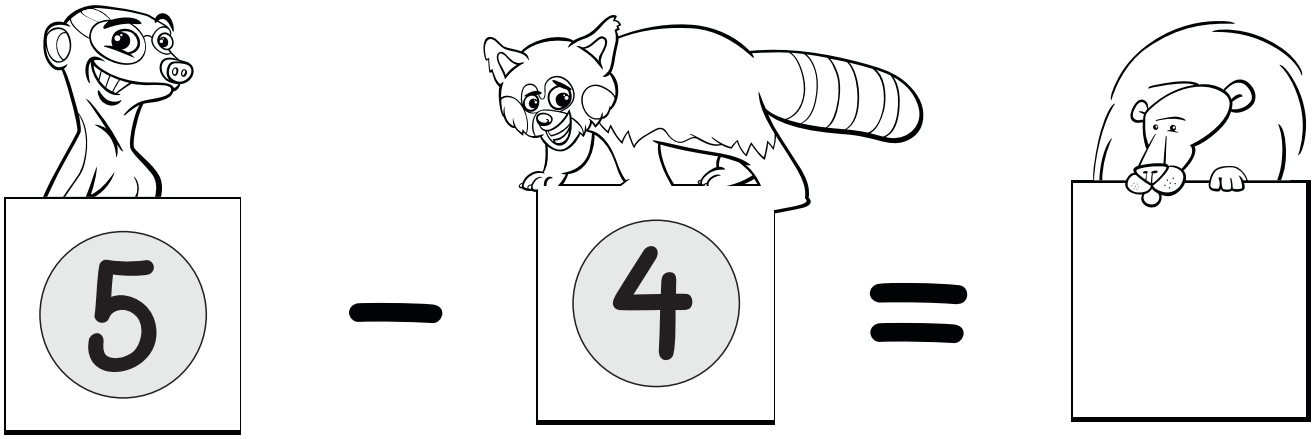

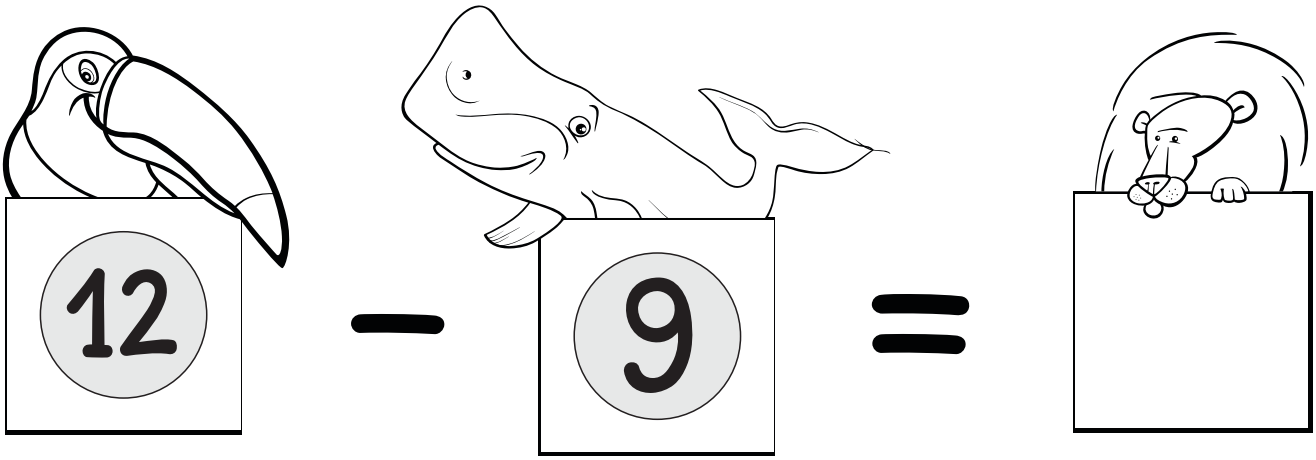

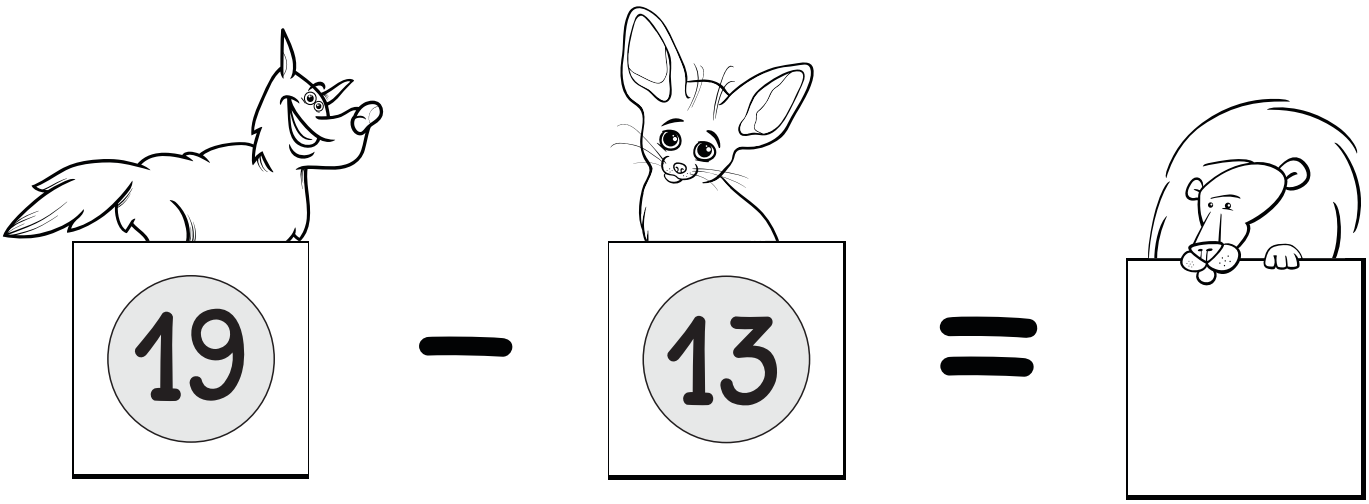

RESOLVA AS SUBTRAÇÕES.